Patnáctý domácí úkol – Blokáda (BNT = bílý na tahu, CNT = černý na tahu)

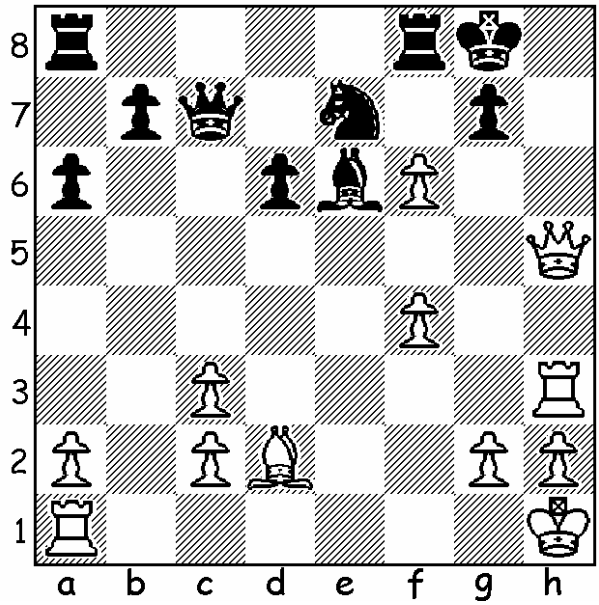

1) BNT

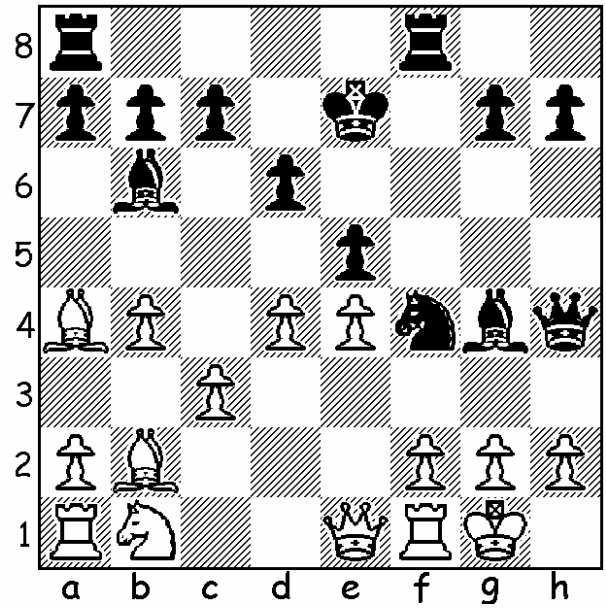

2) CNT

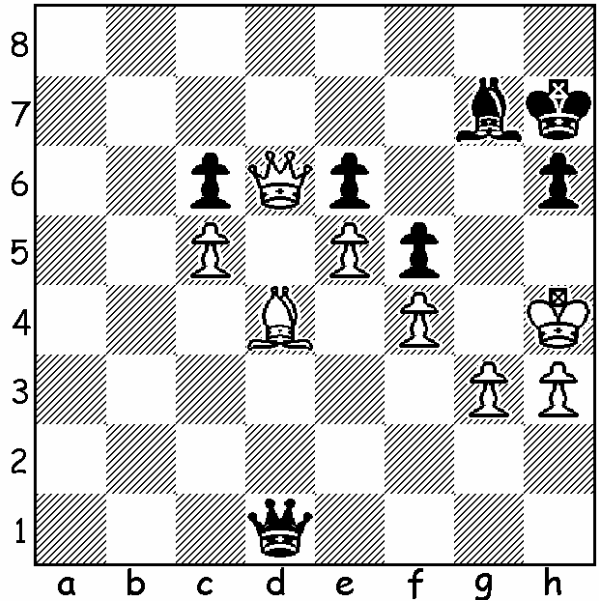

3) CNT

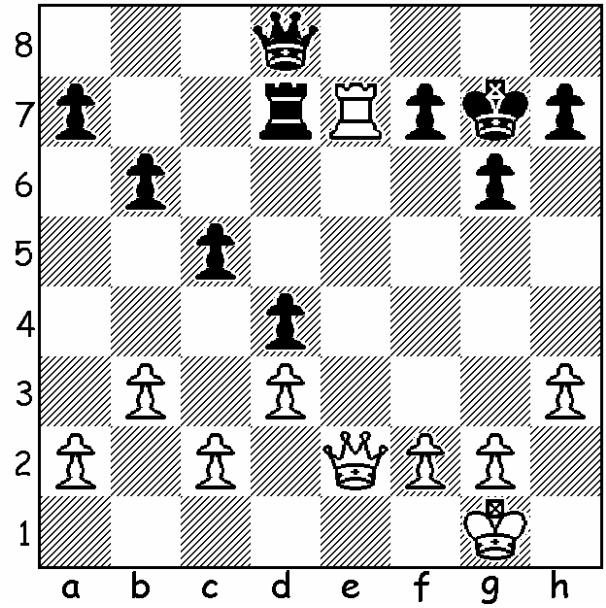

4) BNT

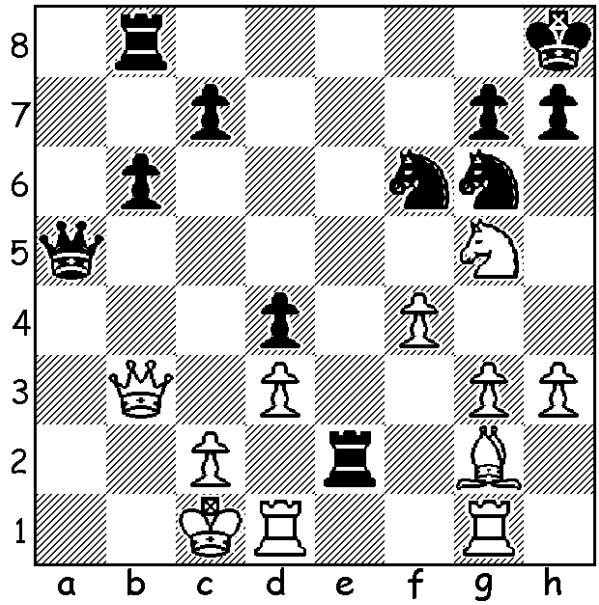

5)

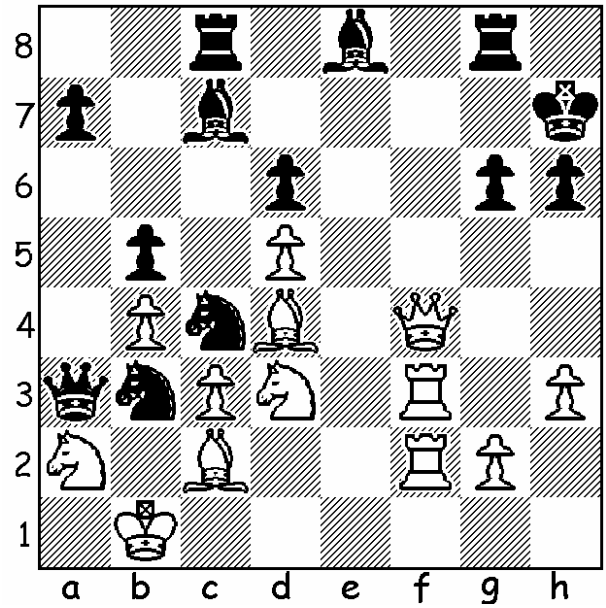

BNT - mat 4.tahem

6) CNT – mat 2.tahem