Desátý domácí úkol - Odlákání

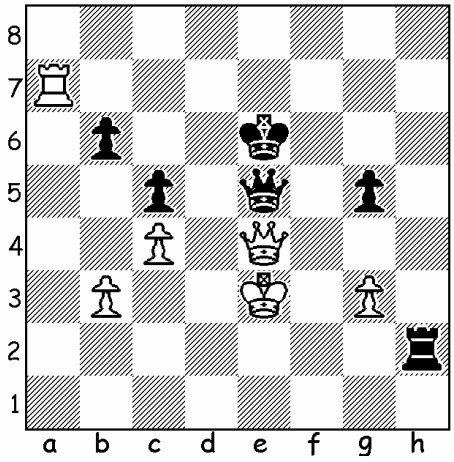

1) BNT

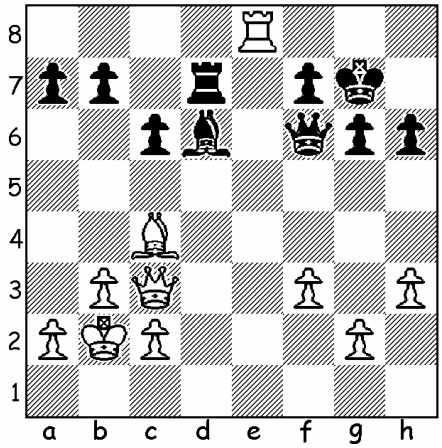

2) BNT

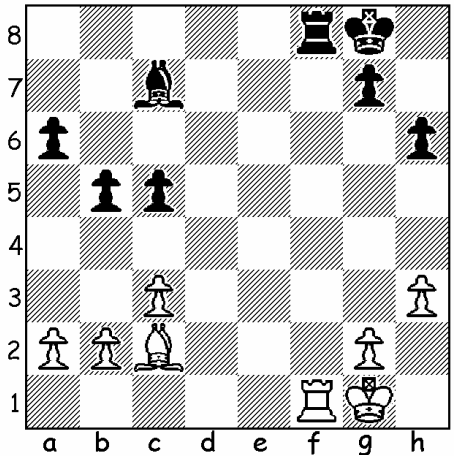

3) BNT

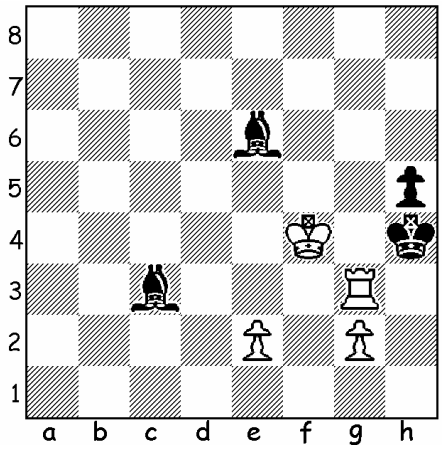

4) CNT

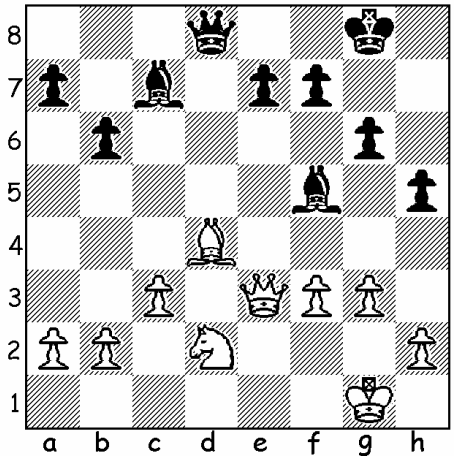

5) CNT

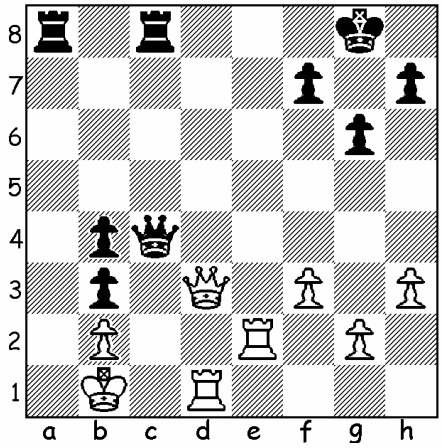

6) BNT

BNT = bílý na tahu, CNT = černý na tahu